# SİMETRİ

- Bir cismin bir doğruya göre eşit uzaklıktaki görüntüsüne simetri denir.
- Simetri aynasına bakılarak görüntünün simetri olup olmadığı anlaşılır.
- Şekilleri iki eş parçaya ayıran doğrulara simetri doğrusu denir.
- Simetri doğruları yatay simetri, dikey simetri ve eğik simetri olabilir.

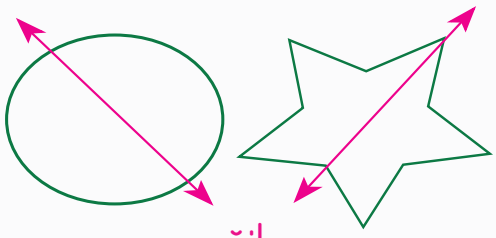

eğik simetri doğrusu

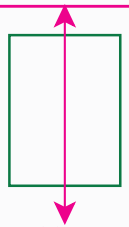

dikey simetri doğrusu

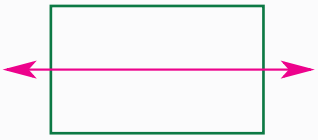

yatay simetri doğrusu

Simetri olan şekilleri işaretleyiniz.

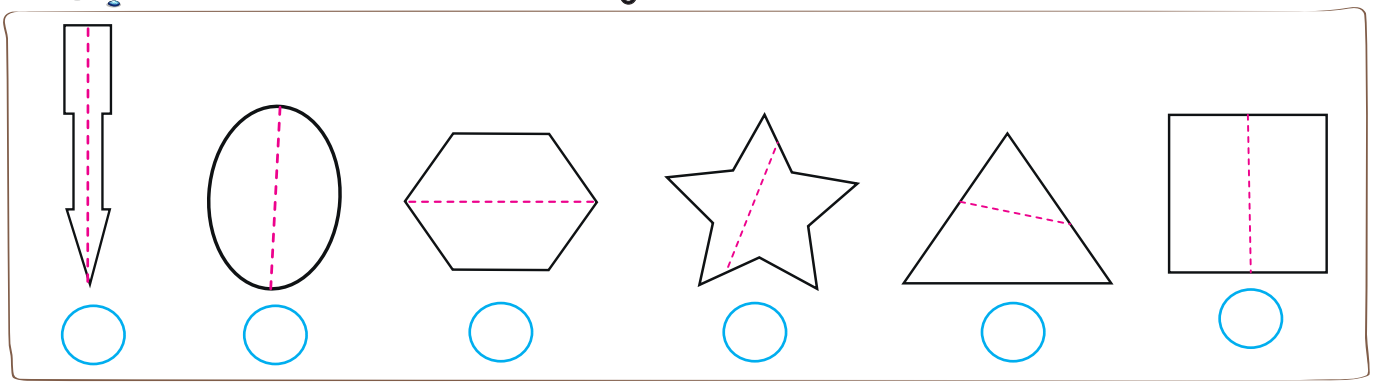

Aşağıdaki şekillerin simetri doğrularını çiziniz.

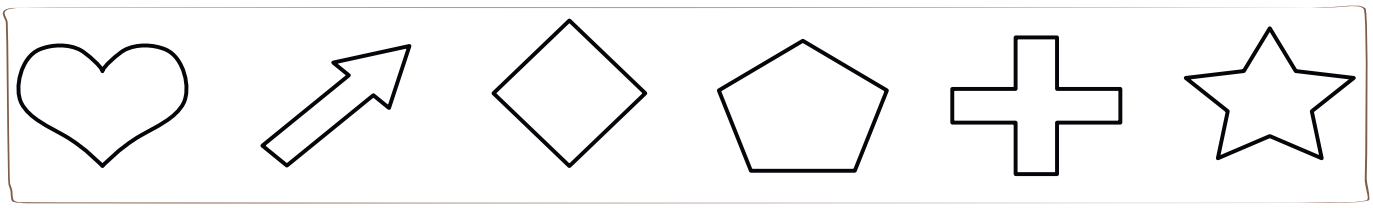

Aşağıdaki şekillerin simetri doğrusuna göre simetriğini çiziniz.

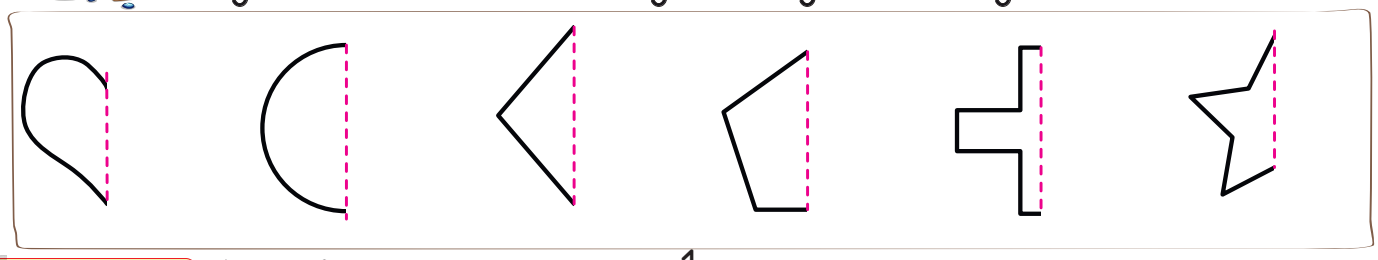

# SİMETRİ

Aynada simetrisi verilen görseli işaretleyelim.

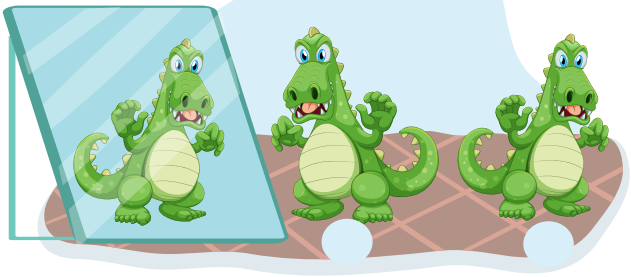

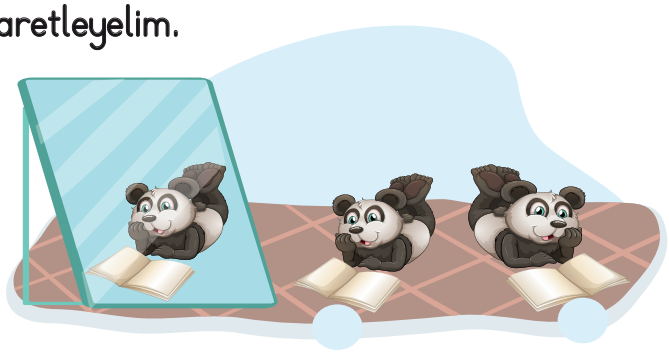

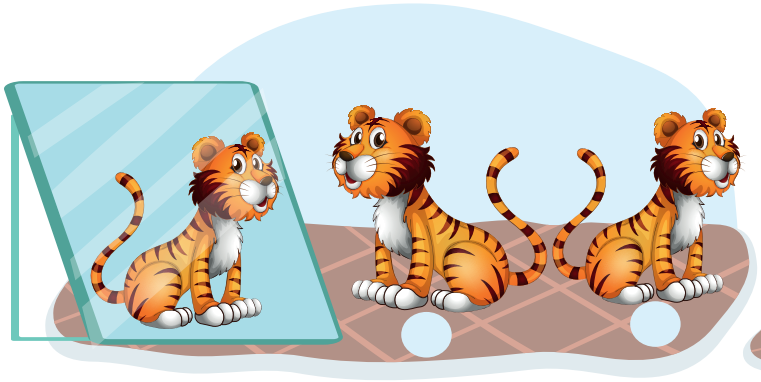

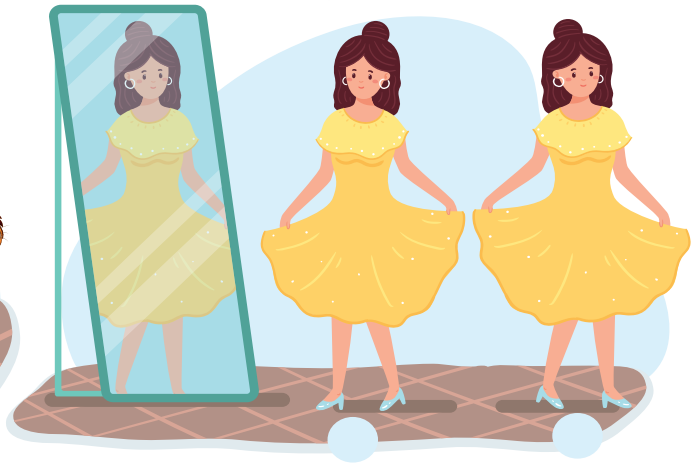

Aşağıdaki şekillerin simetri doğrusuna göre simetriğini çiziniz.

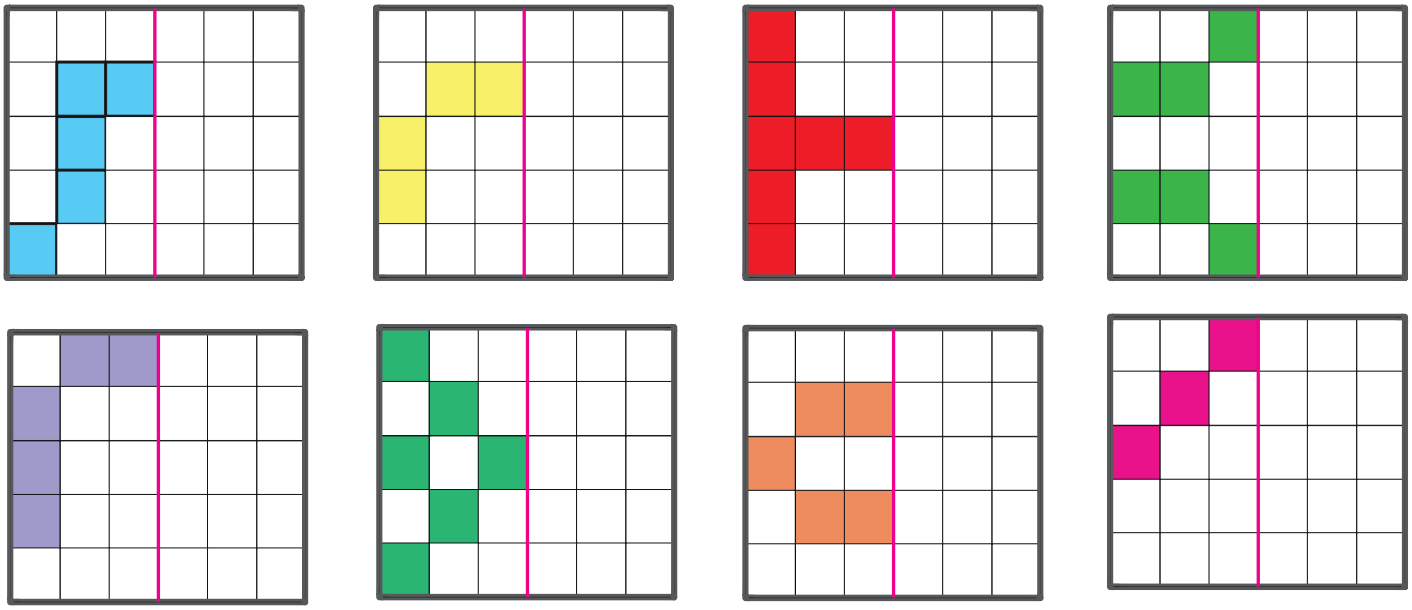

Aşağıdaki harflerin simetri doğrularını çizelim.

U Y A O V M Ö